Storia: leggo l’ora e i minuti.

# L’ORA E I MINUTI

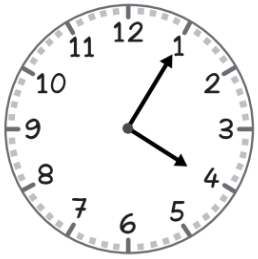

✐1. Osserva gli orologi e scrivi l’ora e i minuti. Segui l’esempio.

4 : 05

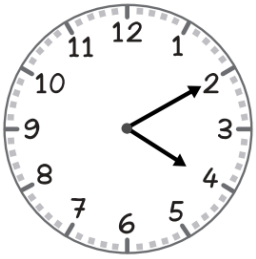

.....

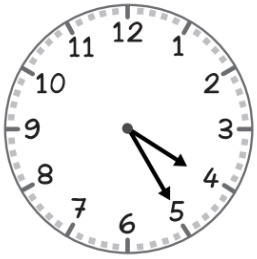

.....

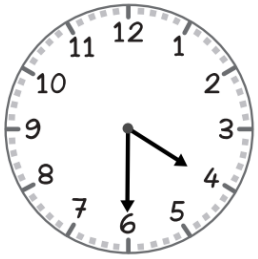

.....

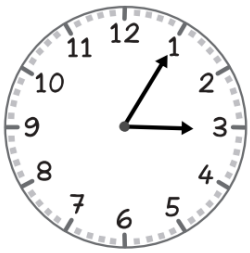

.....

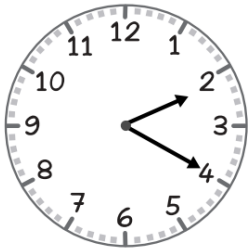

.....

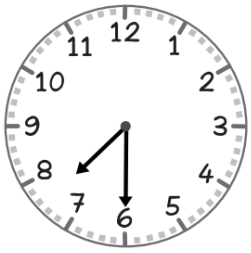

.....

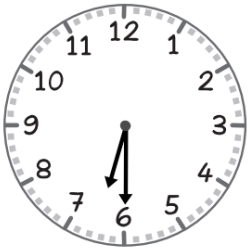

.....

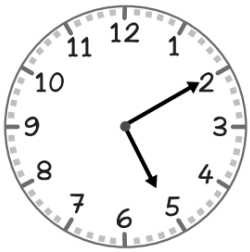

.....

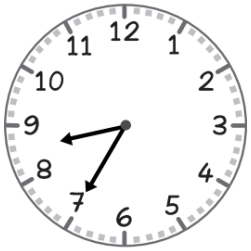

.....

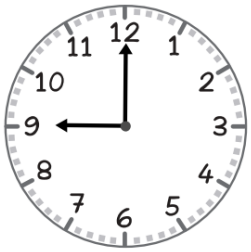

.....

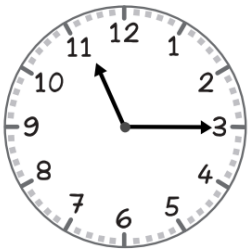

.....

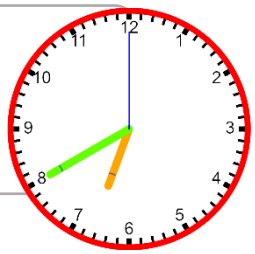

Osserva bene un orologio nell’arco di un’ora. Noterai che più passano i minuti più la lancetta delle ore si avvicina all’ora successiva.

✐2. Con il rosso per le ore e il blu per i minuti disegna le lancette che segnano le…

03 : 20

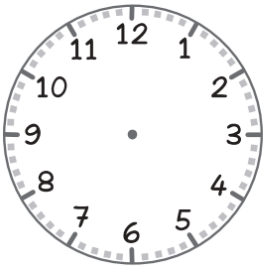

10 : 30

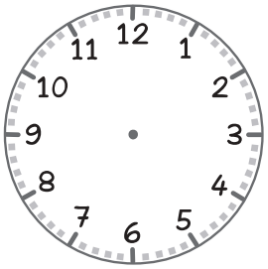

06 : 40

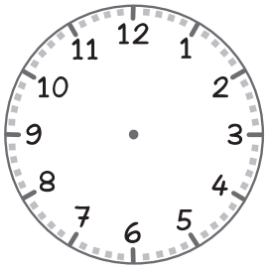

08 : 55

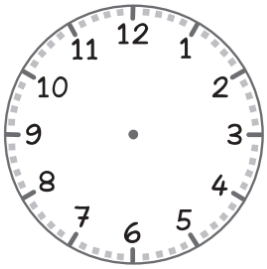

05 : 15

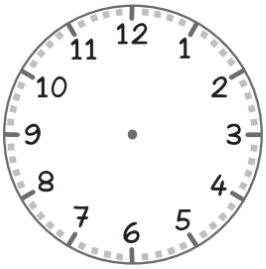

11 : 10

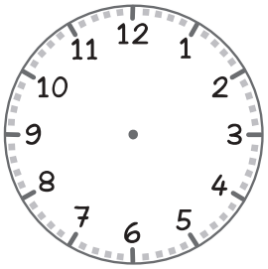

02 : 00

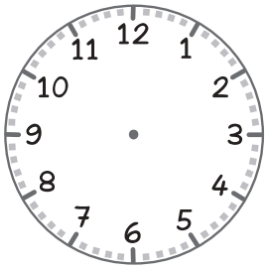

12 : 50

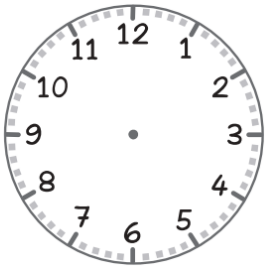

Attenzione! Ora il formato delle ore è con le 24 ore.

15 : 30

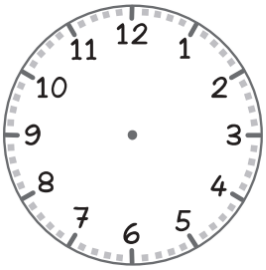

18 : 40

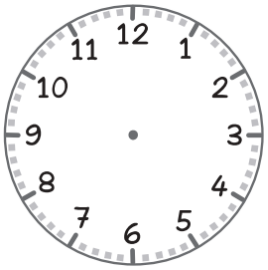

13 : 45

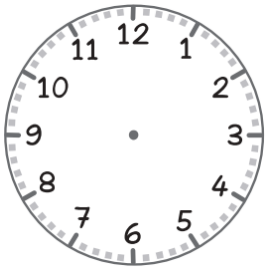

19 : 05

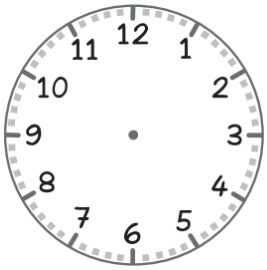

16 : 10

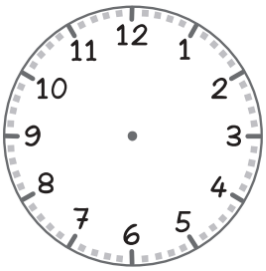

22 : 30

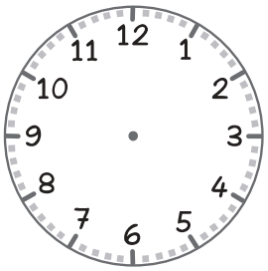

14 : 35

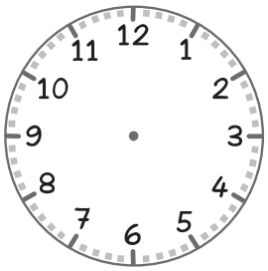

21 : 15

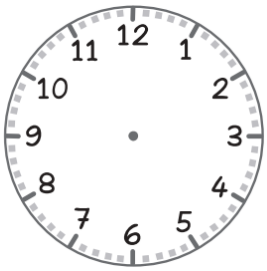